Homework Monday, January 9, 2017 Name: _____ Period: _____

Use the box provided to show a visual example of how to multiply two fractions.

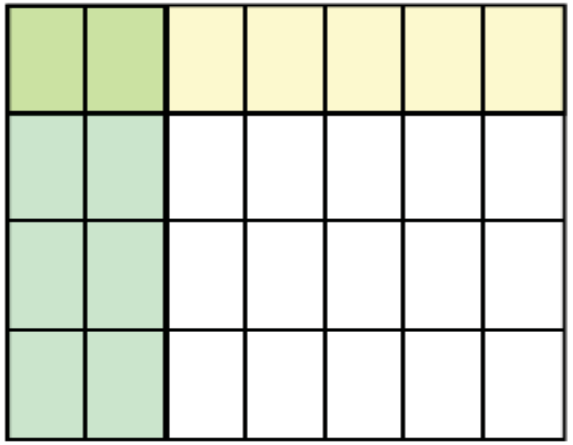

Ex) $\frac{2}{7} \times \frac{1}{4} =$

1) $\frac{1}{4} \times \frac{4}{7} =$

2) $\frac{1}{3} \times \frac{1}{2} =$

3) $\frac{2}{7} \times \frac{2}{4} =$

4) $\frac{2}{8} \times \frac{3}{6} =$

5) $\frac{8}{9} \times \frac{2}{3} =$

6) $\frac{3}{8} \times \frac{1}{2} =$

7) $\frac{2}{6} \times \frac{1}{5} =$

8) $\frac{5}{9} \times \frac{1}{2} =$

9) $\frac{3}{8} \times \frac{2}{9} =$

10) $\frac{5}{9} \times \frac{1}{2} =$

11) $\frac{1}{7} \times \frac{2}{7} =$