Classwork 8.16.19 INTRODUCTION TO UNIT 1 NAME: _____ PERIOD: ____

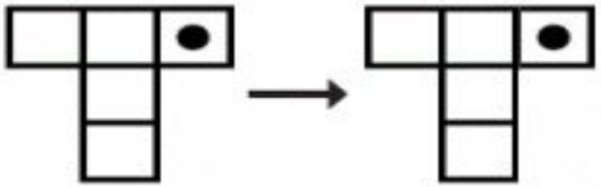

Building vocabulary: Describe two characteristics about each phrase. Ex.) How did each one change?

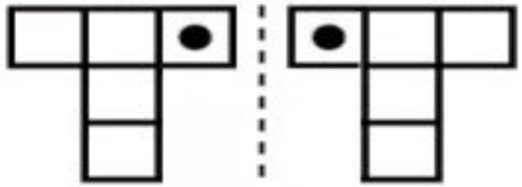

Translation

- Ex.) Figure slid to the right
- Ex.) Figure did not change

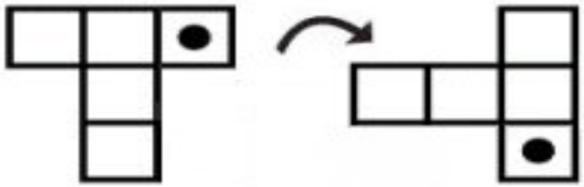

Reflection

- Ex.) Figure reflected over line
- _____

Rotation

- _____
- _____

Part 1:

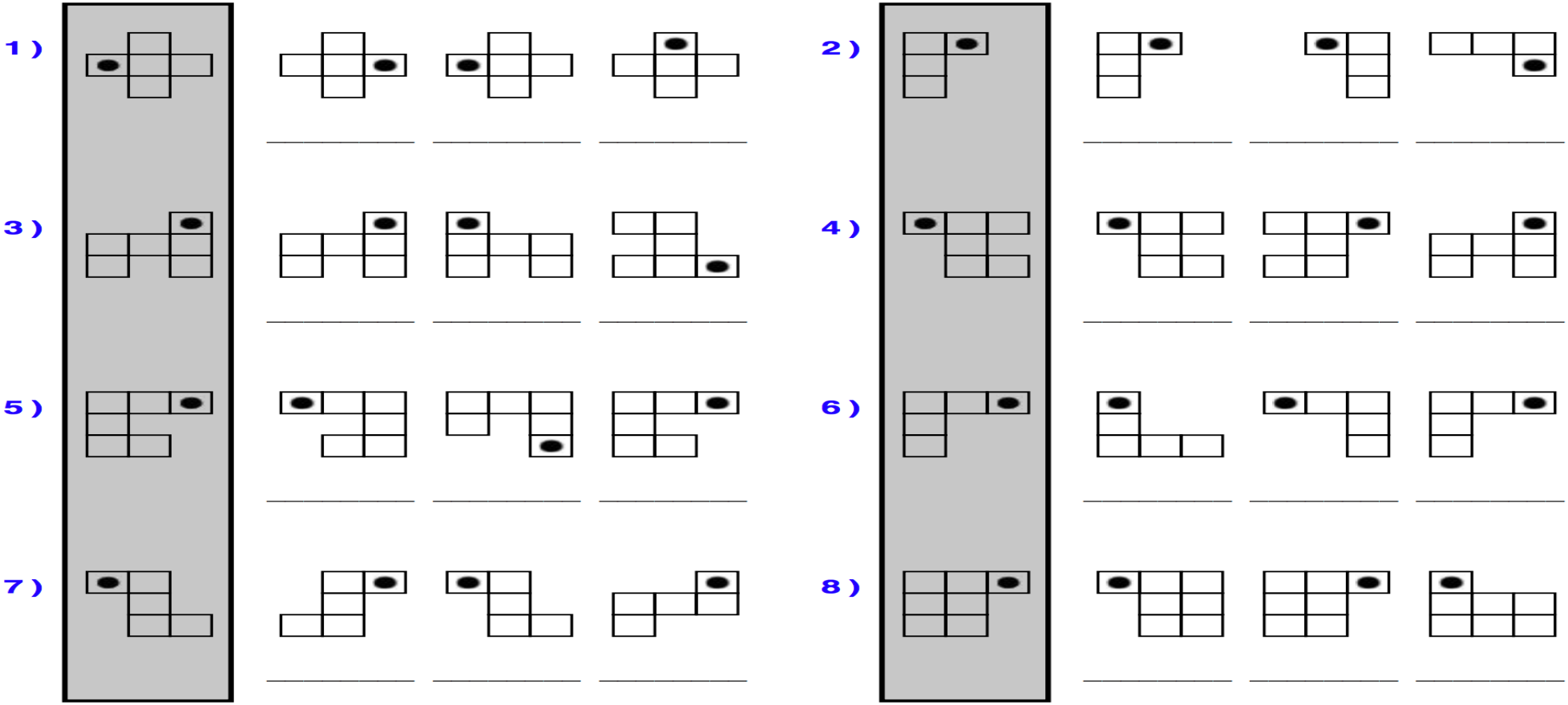

Write the type of transformation shown on each line below (TRANSLATION, REFLECTION, OR ROTATION)

Part 2: Look at the figure in grey box. Determine if each new labeled figure below is true or false. (TRANSLATION, REFLECTION, OR ROTATION). If it is True, do not write anything on the line. If it is False, write the correct word on the line.

1)

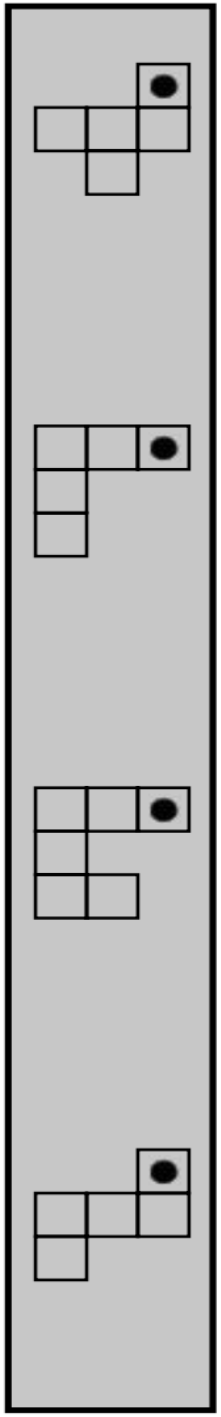

Rotation 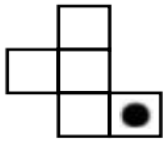 _____

Translation 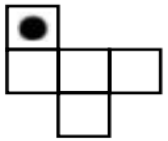 _____

Reflection 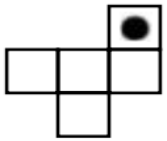 _____

2)

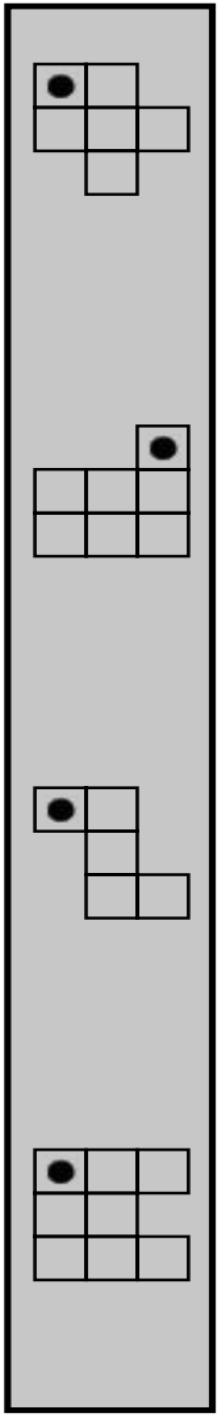

Rotation 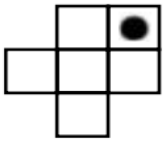 _____

Translation 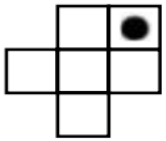 _____

Reflection 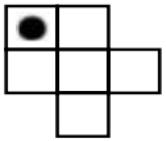 _____

3)

Translation 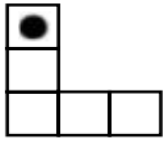 _____

Rotation 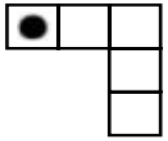 _____

Reflection 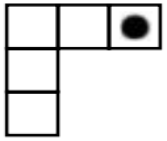 _____

4)

Rotation 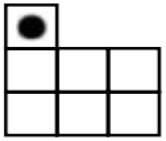 _____

Translation 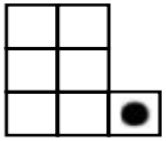 _____

Reflection 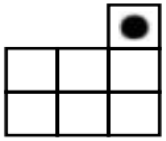 _____

5)

Reflection 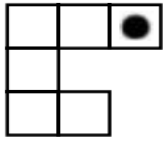 _____

Translation 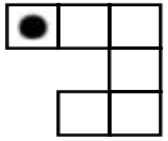 _____

Rotation 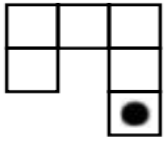 _____

6)

Rotation 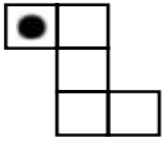 _____

Reflection 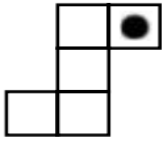 _____

Translation 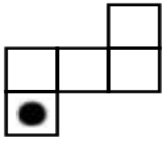 _____

7)

Rotation 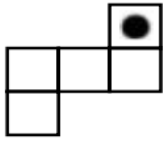 _____

Reflection 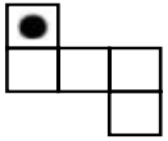 _____

Translation 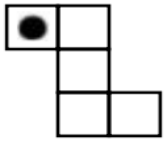 _____

8)

Rotation 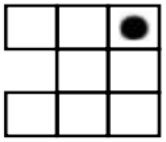 _____

Translation 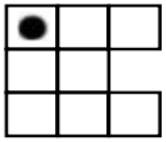 _____

Reflection 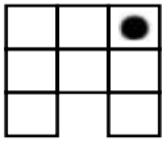 _____